Mål figurene. Skriv svarene under figurene.

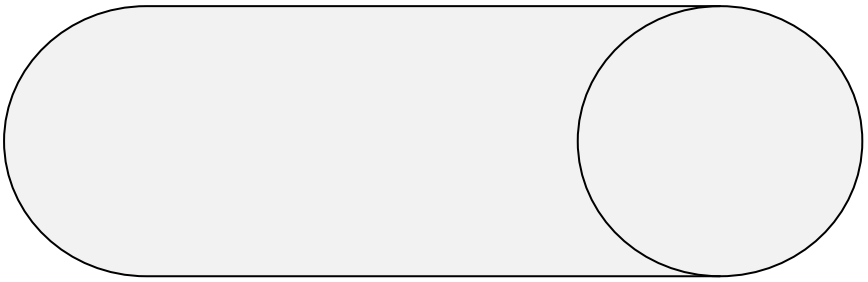

_____

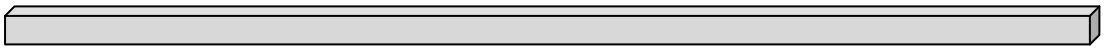

_____

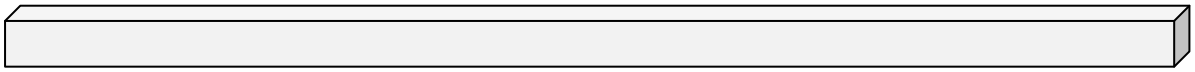

_____

Hvilken av disse bjelkene er lengst?

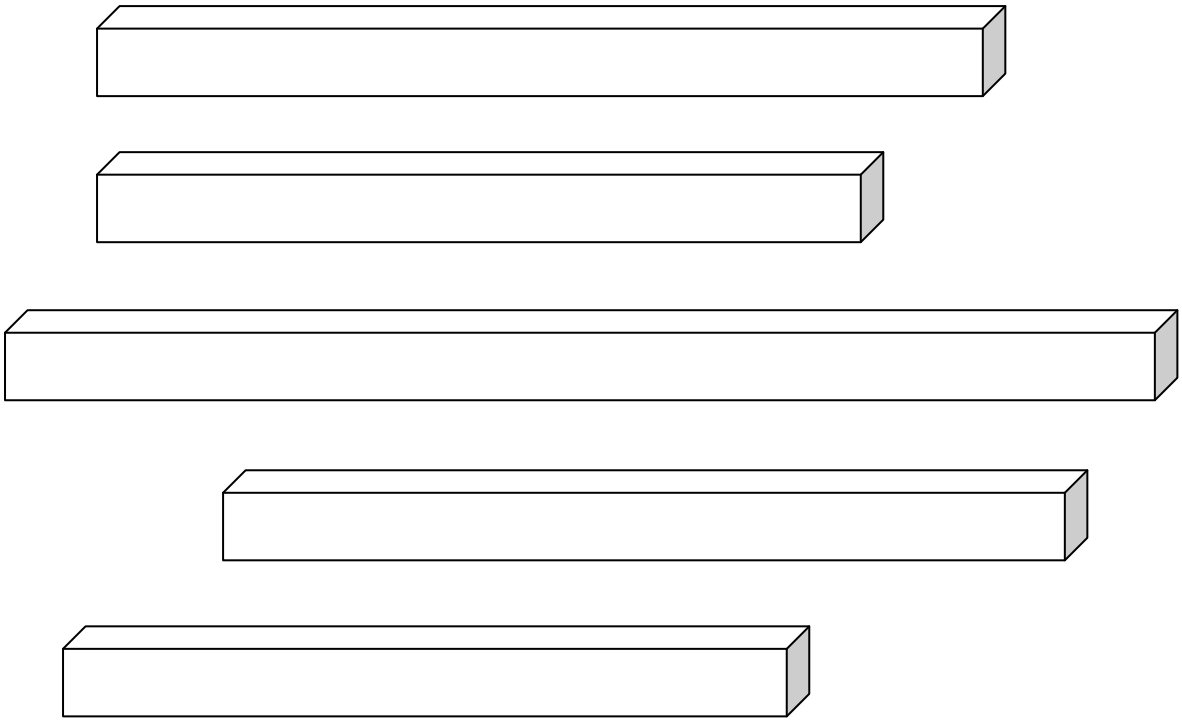

Fargelegg den lengste bjelken.

Hvilken av disse bjelkene er kortest?

Fargelegg den korteste bjelken.

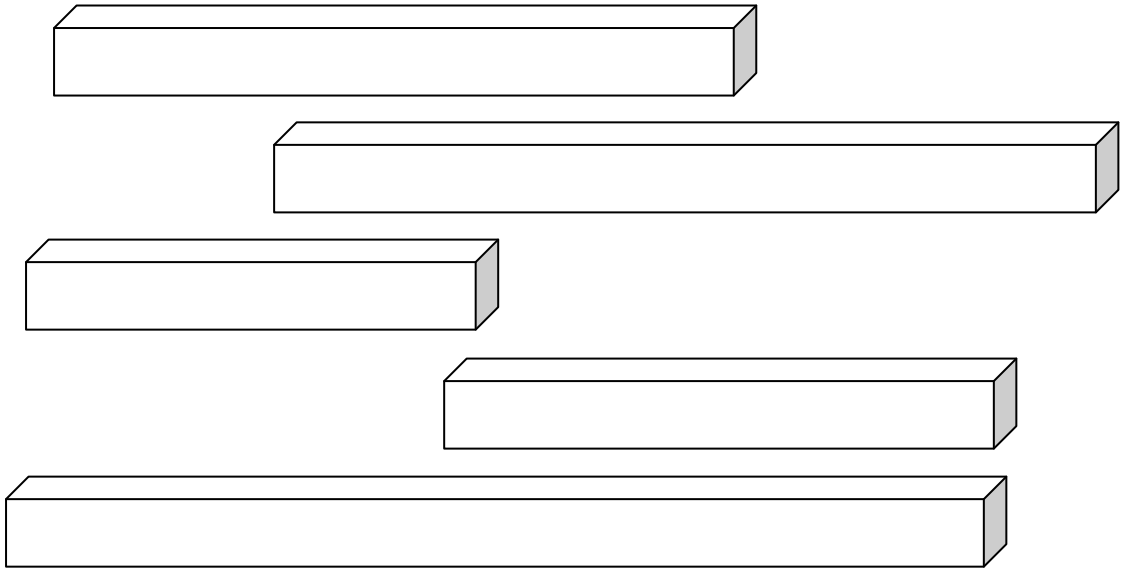

Mål plankene. Fargelegg de to plankene som er like lange.

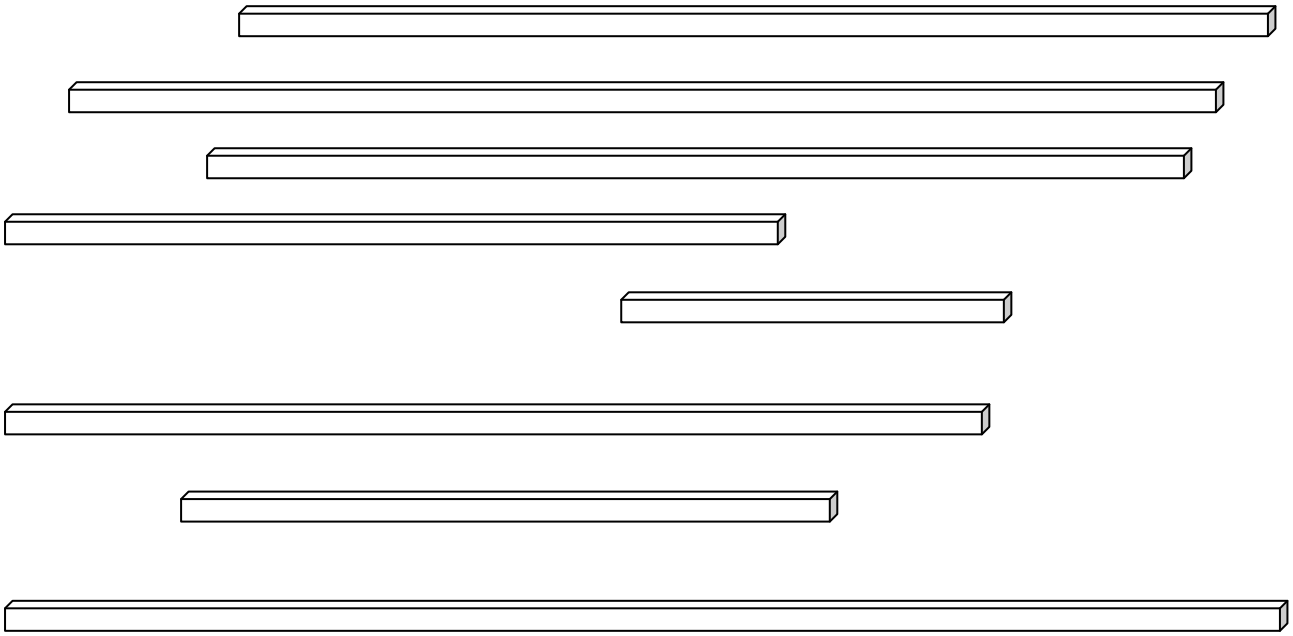

Mål plankene. Fargelegg den korteste.

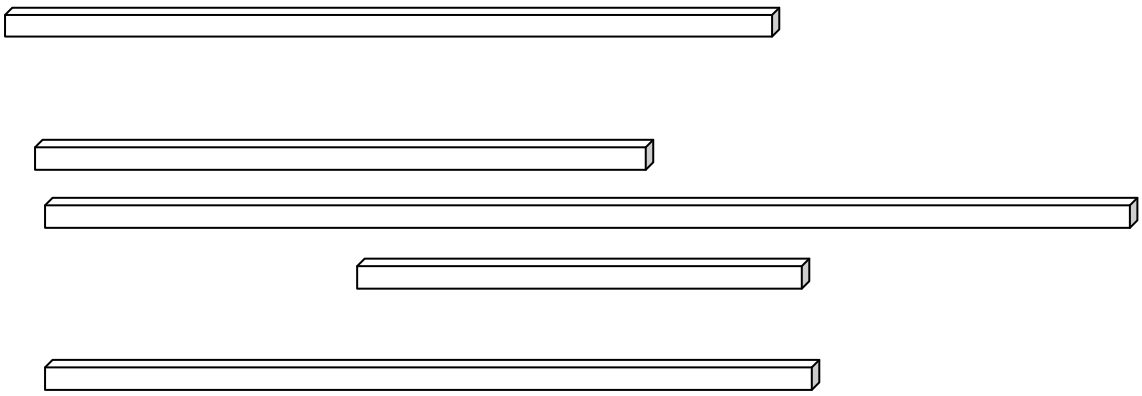