Mål plankene og fargelegg de to plankene som er like lange.

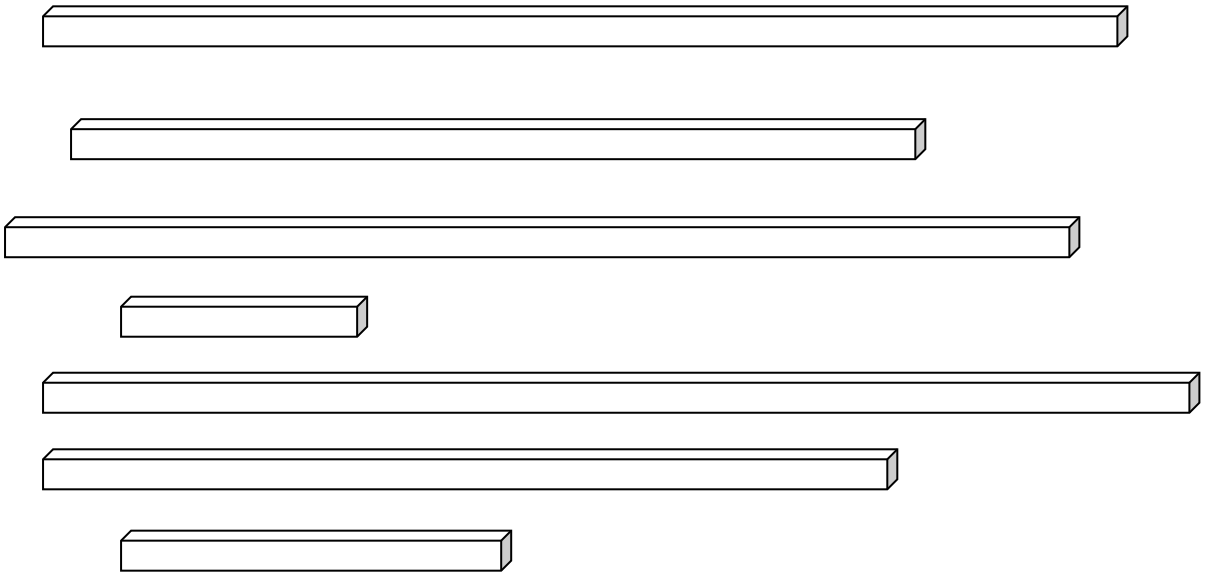

Mål figurene. Skriv svaret under figurene.

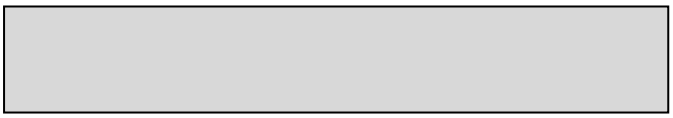

_____

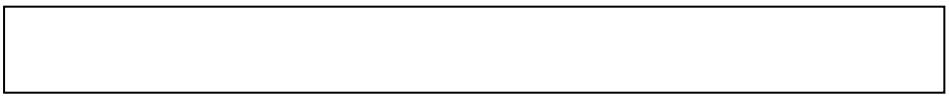

_____

Mål bjelkene og fargelegg den lengste!

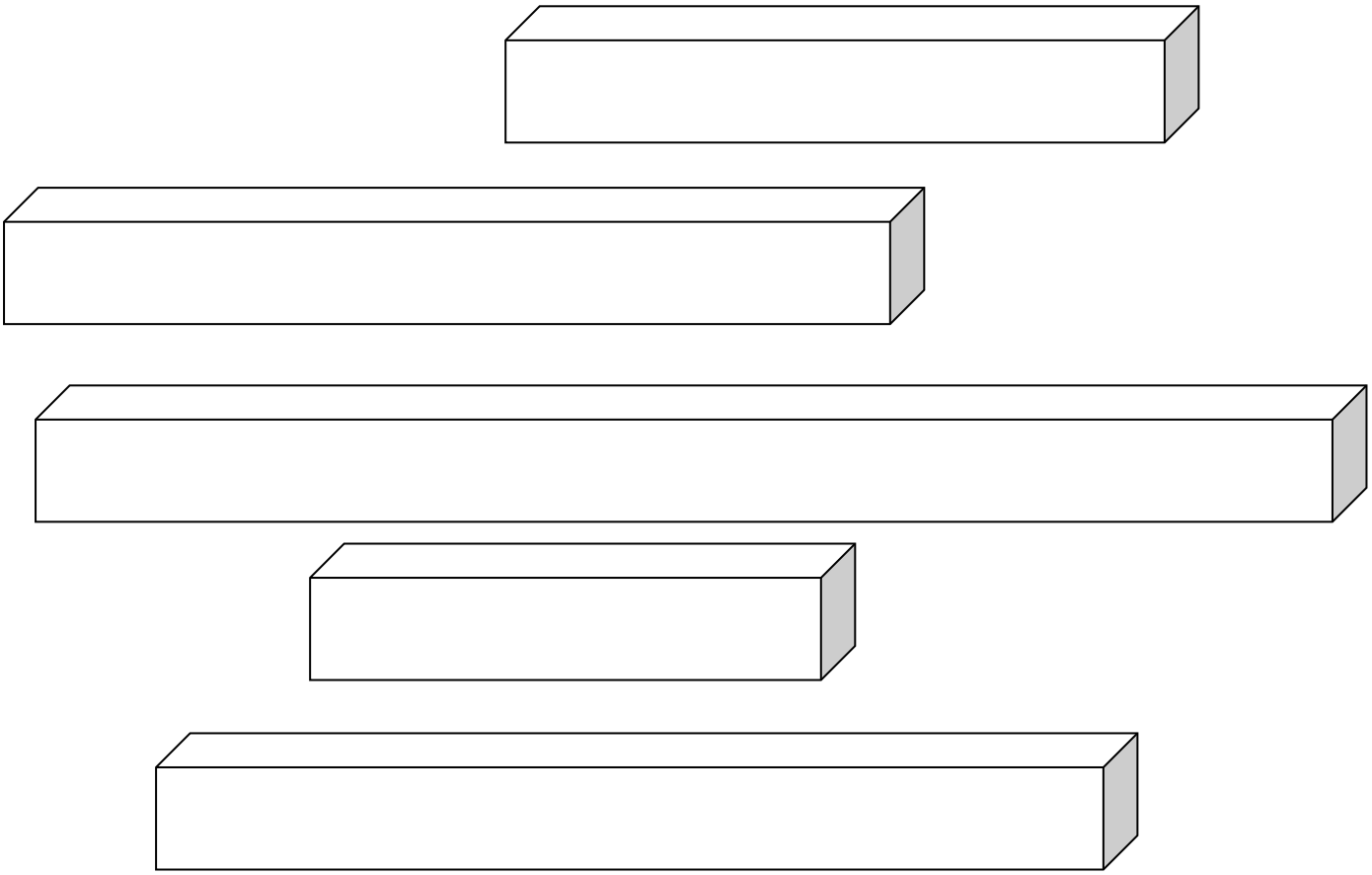

Mål figurene og sett et kryss på de som er like lange.

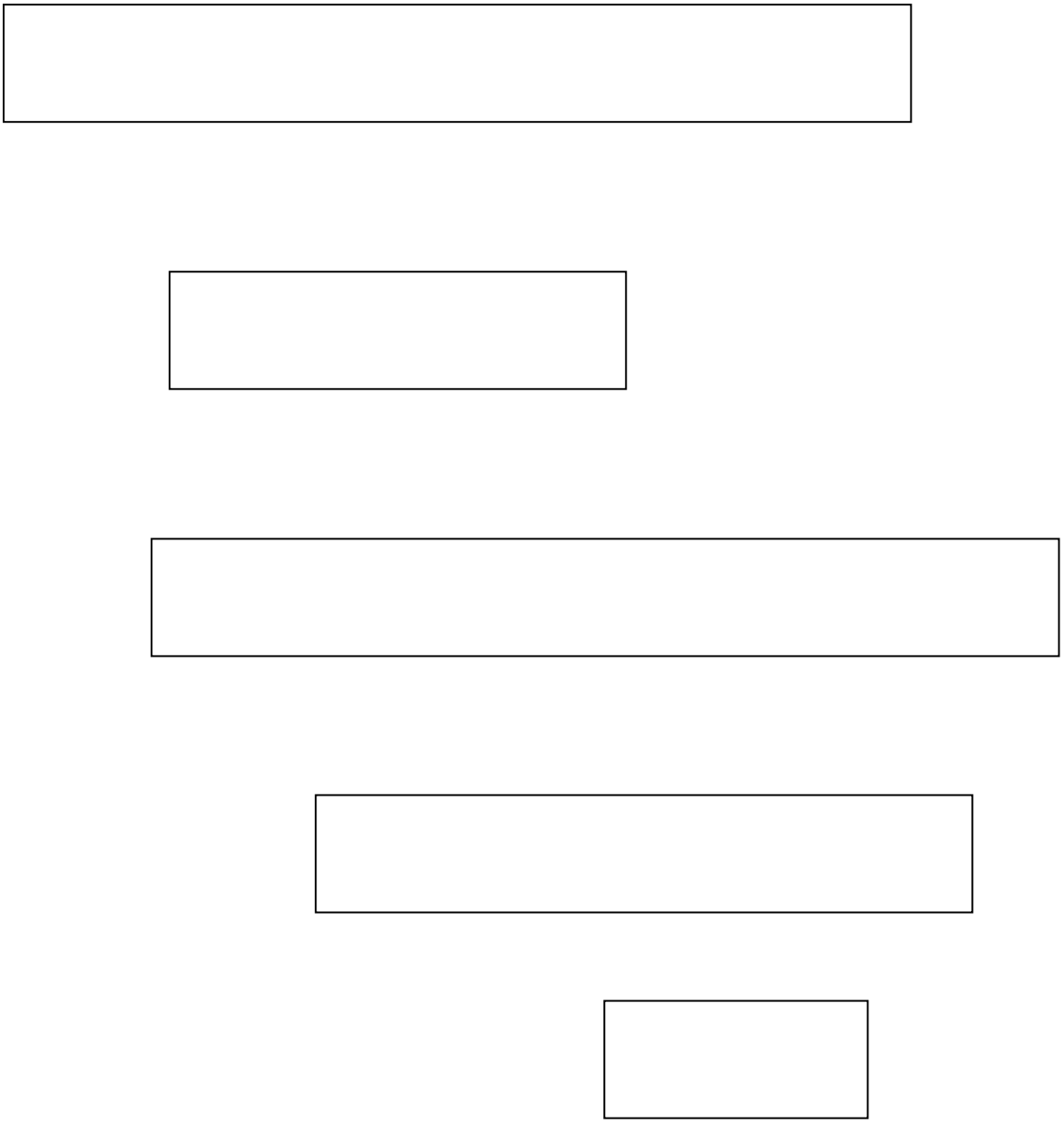